Paper Reference(s)

# 6665/01

# Edexcel GCE

## Core Mathematics C3

## Advanced Subsidiary

## Thursday 13 June 2013 – Morning

## Time: 1 hour 30 minutes

| Materials required for examination | Items included with question papers |
|---|---|
| Mathematical Formulae (Pink) | Nil |

**Candidates may use any calculator allowed by the regulations of the Joint Council for Qualifications. Calculators must not have the facility for symbolic algebra manipulation or symbolic differentiation/integration, or have retrievable mathematical formulae stored in them.**

### Instructions to Candidates

In the boxes above, write your centre number, candidate number, your surname, initials and signature.
Check that you have the correct question paper.
Answer ALL the questions.
You must write your answer for each question in the space following the question.
When a calculator is used, the answer should be given to an appropriate degree of accuracy.

### Information for Candidates

A booklet 'Mathematical Formulae and Statistical Tables' is provided.
Full marks may be obtained for answers to ALL questions.
The marks for the parts of questions are shown in round brackets, e.g. **(2)**.
There are 8 questions in this question paper. The total mark for this paper is 75.
There are 32 pages in this question paper. Any blank pages are indicated.

### Advice to Candidates

You must ensure that your answers to parts of questions are clearly labelled.
You must show sufficient working to make your methods clear to the Examiner.
Answers without working may not gain full credit.

**P43016A**

This publication may only be reproduced in accordance with Edexcel Limited copyright policy.
©2013 Edexcel Limited.

**1.** Given that

$$\frac{3x^4 - 2x^3 - 5x^2 - 4}{x^2 - 4} \equiv ax^2 + bx + c + \frac{dx + e}{x^2 - 4}, \qquad x \neq \pm 2$$

find the values of the constants $a$, $b$, $c$, $d$ and $e$.

**(4)**

---

**2.** Given that

$$\mathrm{f}(x) = \ln x, \qquad x > 0$$

sketch on separate axes the graphs of

(i) $y = \mathrm{f}(x)$,

(ii) $y = |\mathrm{f}(x)|$,

(iii) $y = -\mathrm{f}(x - 4)$.

Show, on each diagram, the point where the graph meets or crosses the $x$-axis.
In each case, state the equation of the asymptote.

**(7)**

---

**3.** Given that

$$2\cos(x + 50)° = \sin(x + 40)°.$$

(*a*) Show, without using a calculator, that

$$\tan x° = \frac{1}{3}\tan 40°.$$

**(4)**

(*b*) Hence solve, for $0 \leq \theta < 360$,

$$2\cos(2\theta + 50)° = \sin(2\theta + 40)°,$$

giving your answers to 1 decimal place.

**(4)**

---

**4.** $$f(x) = 25x^2e^{2x} - 16, \qquad x \in \mathbb{R}.$$

(*a*) Using calculus, find the exact coordinates of the turning points on the curve with equation $y = f(x)$.

**(5)**

(*b*) Show that the equation $f(x) = 0$ can be written as $x = \pm\frac{4}{5}e^{-x}$.

**(1)**

The equation $f(x) = 0$ has a root $\alpha$, where $\alpha = 0.5$ to 1 decimal place.

(*c*) Starting with $x_0 = 0.5$, use the iteration formula

$$x_{n+1} = \frac{4}{5}e^{-x_n}$$

to calculate the values of $x_1$, $x_2$ and $x_3$, giving your answers to 3 decimal places.

**(3)**

(*d*) Give an accurate estimate for $\alpha$ to 2 decimal places, and justify your answer.

**(2)**

---

**5.** Given that

$$x = \sec^2 3y, \qquad 0 < y < \frac{\pi}{6}$$

(*a*) find $\frac{dx}{dy}$ in terms of $y$.

**(2)**

(*b*) Hence show that

$$\frac{dy}{dx} = \frac{1}{6x(x-1)^{\frac{1}{2}}}$$

**(4)**

(*c*) Find an expression for $\frac{d^2y}{dx^2}$ in terms of $x$. Give your answer in its simplest form.

**(4)**

---

**6.** Find algebraically the exact solutions to the equations

(*a*) $\ln(4 - 2x) + \ln(9 - 3x) = 2\ln(x + 1), \quad -1 < x < 2,$

**(5)**

(*b*) $2^x e^{3x+1} = 10.$

Give your answer to (*b*) in the form $\frac{a + \ln b}{c + \ln d}$ where $a$, $b$, $c$ and $d$ are integers.

**(5)**

---

**7.**

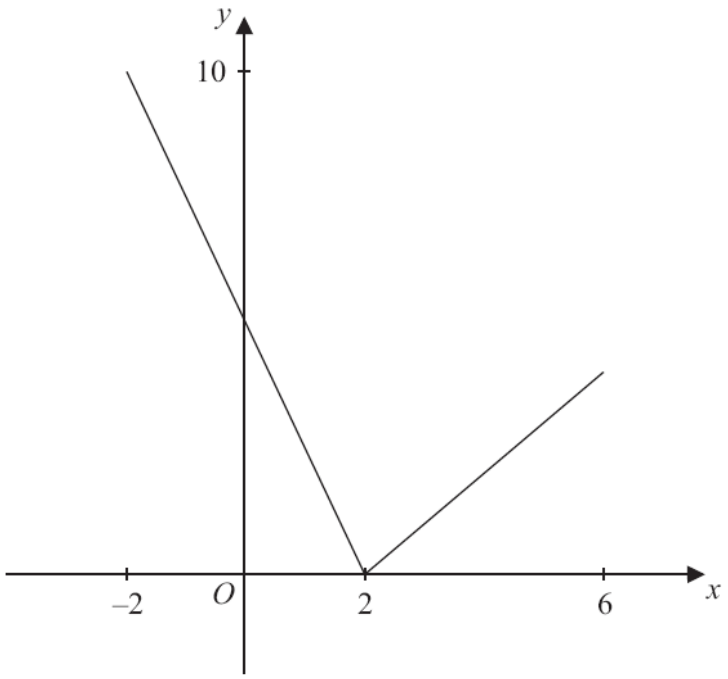

**Figure 1**

The function f has domain $-2 \leq x \leq 6$ and is linear from $(-2, 10)$ to $(2, 0)$ and from $(2, 0)$ to $(6, 4)$. A sketch of the graph of $y = \mathrm{f}(x)$ is shown in Figure 1.

(*a*) Write down the range of f.

**(1)**

(*b*) Find ff(0).

**(2)**

The function g is defined by

$$\mathrm{g} : x \to \frac{4+3x}{5-x}, \qquad x \in \mathbb{R}, \qquad x \neq 5.$$

(*c*) Find $\mathrm{g}^{-1}(x)$.

**(3)**

(*d*) Solve the equation $\mathrm{gf}(x) = 16$.

**(5)**

**8.**

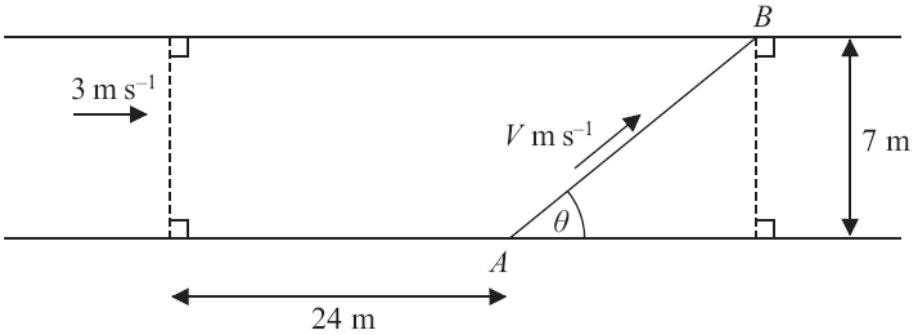


**Figure 2**

Kate crosses a road, of constant width 7 m, in order to take a photograph of a marathon runner, John, approaching at 3 m $s^{-1}$.

Kate is 24 m ahead of John when she starts to cross the road from the fixed point $A$.
John passes her as she reaches the other side of the road at a variable point $B$, as shown in Figure 2.

Kate's speed is $V$ m $s^{-1}$ and she moves in a straight line, which makes an angle $\theta$, $0 < \theta < 150°$, with the edge of the road, as shown in Figure 2.

You may assume that $V$ is given by the formula

$$V = \frac{21}{24\sin\theta + 7\cos\theta}, \qquad 0 < \theta < 150°$$

(*a*) Express $24\sin\theta + 7\cos\theta$ in the form $R\cos(\theta - \alpha)$, where $R$ and $\alpha$ are constants and where $R > 0$ and $0 < \alpha < 90°$, giving the value of $\alpha$ to 2 decimal places.

**(3)**

Given that $\theta$ varies,

(*b*) find the minimum value of $V$.

**(2)**

Given that Kate's speed has the value found in part (*b*),

(*c*) find the distance $AB$.

**(3)**

Given instead that Kate's speed is 1.68 m $s^{-1}$,

(*d*) find the two possible values of the angle $\theta$, given that $0 < \theta < 150°$.

**(6)**

**TOTAL FOR PAPER: 75 MARKS**

**END**

| Question Number | Scheme | Marks |
|---|---|---|
| 1 | $3x^2-2x+7$ | |
| | $x^2(+0x)-4\overline{\big)3x^4-2x^3-5x^2+(0x)-4}$ | |
| | $\underline{3x^4+0x^3-12x^2}$ | |
| | $-2x^3+7x^2+0x$ | |
| By Division | $\underline{-2x^3+0x^2+8x}$ | |
| | $7x^2-8x-4$ | |
| | $\underline{7x^2+0x-28}$ | |
| | $-8x+24$ | |
| | $a=3$ | **B1** |
| | $3x^2-2x.....$ | |
| | $x^2(+0x)-4\overline{\big)3x^4-2x^3-5x^2+(0x)-4}$ | |
| | Long division as far as $\underline{3x^4+0x^3-12x^2}$ | **M1** |
| | $-2x^3+.....$ | |
| | $\underline{-2x^3+.....}$ | |
| | Two of $b=-2 \quad c=7 \quad d=-8 \quad e=24$ | **A1** |
| | All four of $b=-2 \quad c=7 \quad d=-8 \quad e=24$ | **A1** |
| | | **(4 marks)** |

**Notes for Question 1**

B1 Stating $a=3$. This can also be scored by the coefficient of $x^2$ in $3x^2-2x+7$

M1 Using long division by $x^2-4$ and getting as far as the '$x$' term. The coefficients need not be correct. Award if you see the whole number part as $...x^2+...x$ following some working. You may also see this in a table/ grid.
Long division by $(x+2)$ will not score anything until $(x-2)$ has been divided into the new quotient. It is very unlikely to score full marks and the mark scheme can be applied.

A1 Achieving two of $b=-2$ $c=7$ $d=-8$ $e=24$.
The answers may be embedded within the division sum and can be implied.

A1 Achieving all of $b=-2$ $c=7$ $d=-8$ and $e=24$

Accept a correct long division for 3 out of the 4 marks scoring B1M1A1A0

Need to see a=…, b=…, or the values embedded in the rhs for all 4 marks

| Question Number | Scheme | Marks |
|---|---|---|
| **Alt 1**<br><br>**By Multiplication** | * $3x^4 - 2x^3 - 5x^2 - 4 \equiv (ax^2 + bx + c)(x^2 - 4) + dx + e$ | |
| | Compares the $x^4$ terms $a = 3$ | B1 |
| | Compares coefficients to obtain a numerical value of one **further** constant<br>$-2 = b, \quad -5 = -4a + c \Rightarrow c = ..,$ | M1 |
| | Two of $b = -2 \quad c = 7 \quad d = -8 \quad e = 24$ | A1 |
| | All four of $b = -2 \quad c = 7 \quad d = -8 \quad e = 24$ | A1 |
| | | **(4 marks)** |

**Notes for Question 2**

B1 Stating $a = 3$. This can also be scored for writing $3x^4 = ax^4$

M1 Multiply out expression given to get *. Condone slips only on signs of either expression.
Then compare the coefficient of any term (other than $x^4$) to obtain a numerical value of one further constant. In reality this means a valid attempt at either *b* or *c*
The method may be implied by a correct additional constant to *a*.

A1 Achieving two of $b = -2 \; c = 7 \; d = -8 \; e = 24$

A1 Achieving all of $b = -2 \; c = 7 \; d = -8$ and $e = 24$

| Question Number | Scheme | Marks |
|---|---|---|
| **2(i)** | 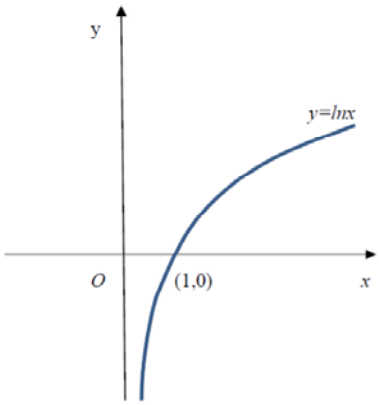 <br>*ln* graph crossing *x* axis at (1,0) and asymptote at *x*=0 | B1 |
| **2(ii)** | 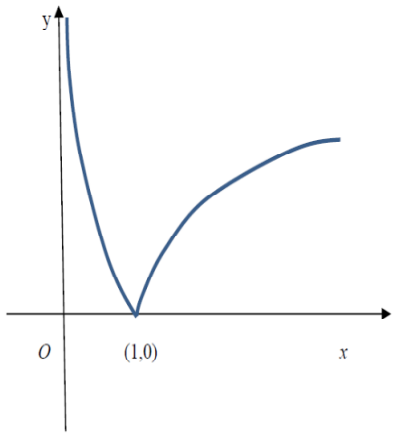 <br>Shape including cusp<br>Touches or crosses the *x* axis at (1,0)<br>Asymptote given as *x*=0 | B1ft<br>B1ft<br>B1 |
| **2(iii)** | 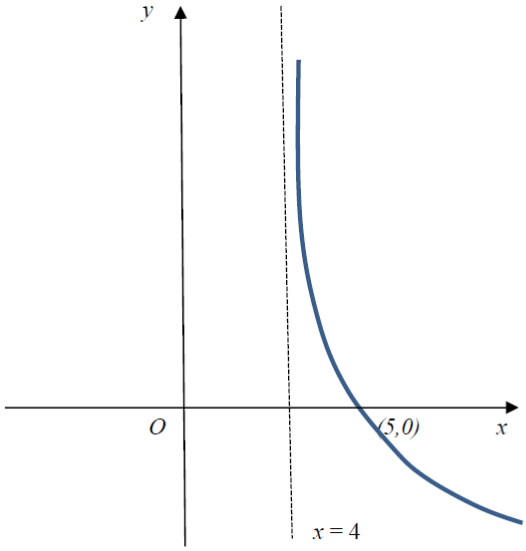 <br>Shape<br>Crosses at (5, 0)<br>Asymptote given as *x*=4 | B1<br>B1ft<br>B1<br><br>**(7 marks)** |

## Notes for Question 2

(i) B1 Correct shape, correct position and passing through (1, 0).
Graph must 'start' to the rhs of the $y$ - axis in quadrant 4 with a gradient that is large. The gradient then decreases as it moves through (1, 0) into quadrant 1. There must not be an obvious maximum point but condone 'slips'. Condone the point marked (0,1) on the correct axis. See practice and qualification for clarification. **Do not with hold this mark if ($x$=0) the asymptote is incorrect or not given**.

(ii) B1ft Correct shape **including the cusp** wholly contained in quadrant 1.
The shape to the rhs of the cusp should have a decreasing gradient and must not have an obvious maximum.. The shape to the lhs of the cusp should not bend backwards past (1,0)
Tolerate a 'linear' looking section here but not one with incorrect curvature (See examples sheet (ii) number 3. For further clarification see practice and qualification items.
Follow through on an incorrect sketch in part (i) as long as it was above and below the $x$ axis.

B1ft The curve touches or crosses the $x$ axis at (1, 0). Allow for the curve passing through a point marked '1' on the $x$ axis. Condone the point marked on the correct axis as (0, 1)
Follow through on an incorrect intersection in part (i).

B1 Award for the asymptote to the curve given/ marked as $x = 0$. Do not allow for it given/ marked as 'the $y$ axis'. There must be a graph for this mark to be awarded, and there must be an asymptote on the graph at $x = 0$. Accept if $x$=0 is drawn separately to the y axis.

(iii)

B1 Correct shape.
The gradient should always be negative and becoming less steep. It must be approximately infinite at the *lh* end and not have an obvious minimum. The lh end must not bend 'forwards' to make a C shape. The position is not important for this mark. See practice and qualification for clarification.

B1ft The graph crosses (or touches) the $x$ axis at (5, 0). Allow for the curve passing through a point marked '5' on the $x$ axis. Condone the point marked on the correct axis as (0, 5)
Follow through on an incorrect intersection in part (i). Allow for $((i)+4,0)$

B1 The asymptote is given/ marked as $x = 4$. There must be a graph for this to be awarded and there must be an asymptote on the graph (in the correct place to the rhs of the $y$ axis).

If the graphs are not labelled as (i), (ii) and (iii) mark them in the order that they are given.

**Examples of graphs in number 2**

Part (i)

**Condoned**

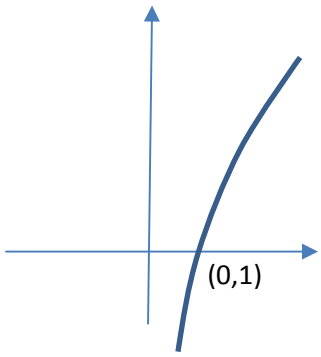


**Not condoned**

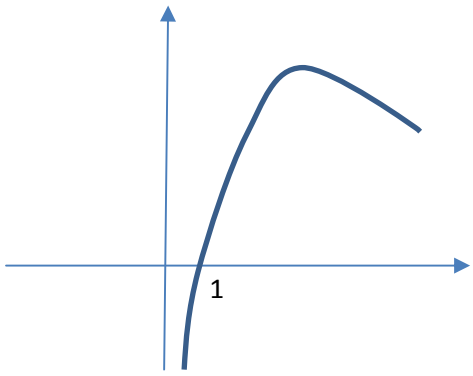


**Condone**

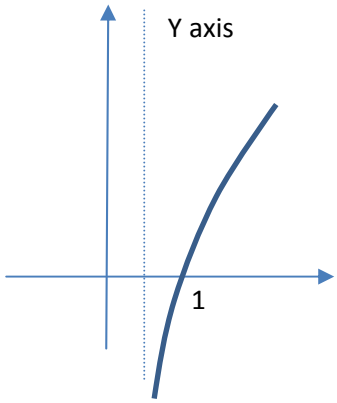


Part (ii)

**1,1,1**

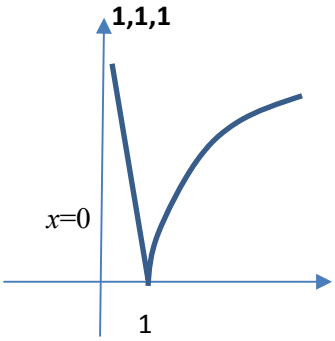


**0,1,1,**

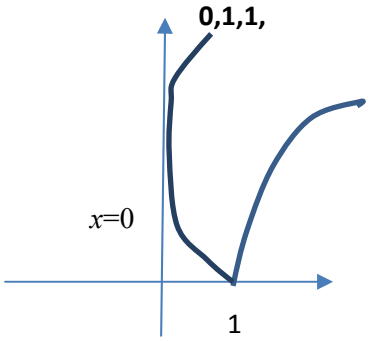


**0,1,0,**

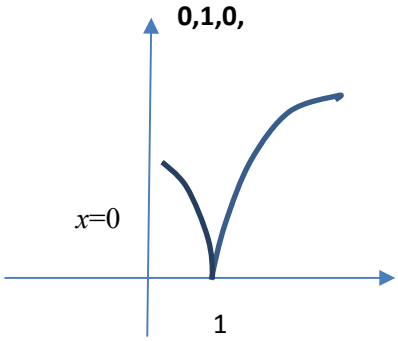


Example of follow through in part (ii) and (iii)

**(i) B0**

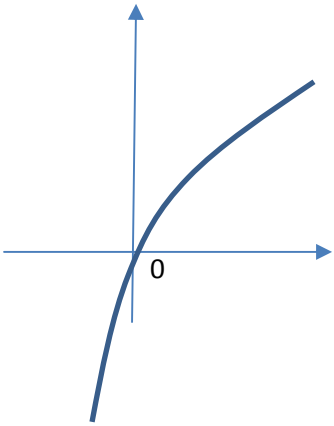


**(ii) B1ftB1ftB0**

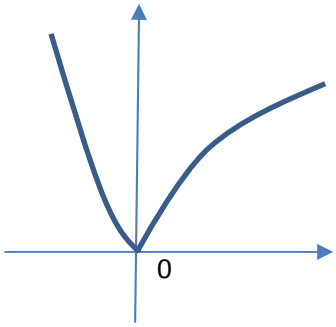


**(iii) B0B1ftB0**

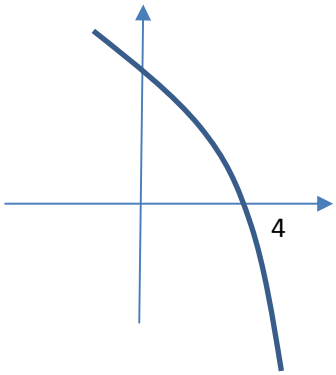

| Question Number | Scheme | Marks |
|---|---|---|
| 3(a) | $2\cos x\cos 50 - 2\sin x\sin 50 = \sin x\cos 40 + \cos x\sin 40$ | M1 |
| | $\sin x(\cos 40 + 2\sin 50) = \cos x(2\cos 50 - \sin 40)$ | |
| | $\div\cos x \Rightarrow \tan x(\cos 40 + 2\sin 50) = 2\cos 50 - \sin 40$ | M1 |
| | $\tan x = \dfrac{2\cos 50 - \sin 40}{\cos 40 + 2\sin 50}$, (or numerical answer awrt 0.28) | A1 |
| | States or uses cos50 = sin40 and cos40 =sin50 and so $\tan x^{\circ} = \frac{1}{3}\tan 40^{\circ}$ * cao | A1 * |
| | | **(4)** |
| (b) | Deduces $\tan 2\theta = \frac{1}{3}\tan 40$ | M1 |
| | $2\theta =$ 15.6 so $\theta =$ awrt 7.8(1) One answer | A1 |
| | Also $2\theta =$ 195.6, 375.6 , 555.6 $\Rightarrow \theta = ..$ | M1 |
| | $\theta =$ awrt 7.8 , 97.8, 187.8, 277.8 All 4 answers | A1 |
| | | **(4)** |
| | | **[8 marks ]** |
| **Alt 1** 3(a) | $2\cos x\cos 50 - 2\sin x\sin 50 = \sin x\cos 40 + \cos x\sin 40$ | M1 |
| | $2\cos x\sin 40 - 2\sin x\cos 40 = \sin x\cos 40 + \cos x\sin 40$ | |
| | $\div\cos x \Rightarrow 2\sin 40 - 2\tan x\cos 40 = \tan x\cos 40 + \sin 40$ | M1 |
| | $\tan x = \dfrac{\sin 40}{3\cos 40}$( or numerical answer awrt 0.28), $\Rightarrow \tan x = \dfrac{1}{3}\tan 40$ | A1,A1 |
| **Alt 2** 3(a) | $2\cos(x+50) = \sin(x+40) \Rightarrow 2\sin(40-x) = \sin(x+40)$ | |
| | $2\cos x\sin 40 - 2\sin x\cos 40 = \sin x\cos 40 + \cos x\sin 40$ | M1 |
| | $\div\cos x \Rightarrow 2\sin 40 - 2\tan x\cos 40 = \tan x\cos 40 + \sin 40$ | M1 |
| | $\tan x = \dfrac{\sin 40}{3\cos 40}$( or numerical answer awrt 0.28), $\Rightarrow \tan x = \dfrac{1}{3}\tan 40$ | A1,A1 |

## Notes for Question 3

(a)

M1 Expand both expressions using $\cos(x+50)=\cos x\cos 50-\sin x\sin 50$ and $\sin(x+40)=\sin x\cos 40+\cos x\sin 40$. Condone a missing bracket on the lhs.
The terms of the expansions must be correct as these are given identities. You may condone a sign error on one of the expressions.
Allow if written separately and not in a connected equation.

M1 Divide by $\cos x$ to reach an equation in $\tan x$.
Below is an example of M1M1 with incorrect sign on left hand side
$2\cos x\cos 50+2\sin x\sin 50=\sin x\cos 40+\cos x\sin 40$
$\Rightarrow 2\cos 50+2\tan x\sin 50=\tan x\cos 40+\sin 40$
This is independent of the first mark.

A1 $\tan x=\dfrac{2\cos 50-\sin 40}{\cos 40+2\sin 50}$
Accept for this mark $\tan x=$ awrt 0.28... as long as M1M1 has been achieved.

A1* States or uses cos50=sin40 and cos40=sin50 leading to showing
$$\tan x=\frac{2\cos 50-\sin 40}{\cos 40+2\sin 50}=\frac{\sin 40}{3\cos 40}=\frac{1}{3}\tan 40$$
This is a given answer and all steps above must be shown. The line above is acceptable.
Do not allow from $\tan x=$ awrt 0.28...

(b)

M1 For linking part (a) with (b). Award for writing $\tan 2\theta=\frac{1}{3}\tan 40$

A1 Solves to find one solution of $\theta$ which is usually (awrt) 7.8

M1 Uses the correct method to find at least another value of $\theta$. It must be a full method but can be implied by any correct answer.

Accept $\theta=\dfrac{180+their\alpha}{2},(or)\dfrac{360+their\alpha}{2},(or)\dfrac{540+their\alpha}{2}$

A1 Obtains all four answers awrt 1dp. $\theta=7.8, 97.8, 187.8, 277.8$.
Ignore any extra solutions outside the range.
Withhold this mark for extras inside the range.
Condone a different variable. Accept $x$= 7.8, 97.8, 187.8, 277.8

Answers fully given in radians, loses the first A mark.
Acceptable answers in rads are awrt 0.136, 1.71, 3.28, 4.85
Mixed units can only score the first M 1

| Question Number | Scheme | Marks |
|---|---|---|
| 4(a) | $f'(x) = 50x^2e^{2x} + 50xe^{2x}$ oe. | M1A1 |
| | Puts $f'(x) = 0$ to give $x$ = -1 and $x$ = 0 or one coordinate | dM1A1 |
| | Obtains $(0,-16)$ and $(-1, 25e^{-2}-16)$ CSO | A1 |
| | | **(5)** |
| (b) | Puts $25x^2e^{2x} - 16 = 0 \Rightarrow x^2 = \frac{16}{25}e^{-2x} \Rightarrow x = \pm\frac{4}{5}e^{-x}$ | B1* |
| | | **(1)** |
| (c) | Subs $x_0 = 0.5$ into $x = \frac{4}{5}e^{-x} \Rightarrow x_1 =$ awrt 0.485 | M1A1 |
| | $\Rightarrow x_2 =$ awrt 0.492, $x_3 =$ awrt 0.489 | A1 |
| | | **(3)** |
| (d) | $\alpha = 0.49$ | B1 |
| | $f(0.485) = -0.487, f(0.495) = (+)0.485$, sign change and deduction | B1 |
| | | **(2)** |
| | | **(11 marks)** |

## Notes for Question 4

**No marks can be scored in part (a) unless you see differentiation as required by the question**.

(a)

M1 Uses $vu' + uv'$. If the rule is quoted it must be correct.

It can be implied by their $u = .., v = ..., u' = ..., v' = ...$ followed by their $vu' + uv'$

If the rule is not quoted nor implied only accept answers of the form $Ax^2e^{2x} + Bxe^{2x}$

A1 $f'(x) = 50x^2e^{2x} + 50xe^{2x}$.

Allow un simplified forms such as $f'(x) = 25x^2 \times 2e^{2x} + 50x \times e^{2x}$

dM1 Sets $f'(x) = 0$, factorises out/ or cancels the $e^{2x}$ leading to at least one solution of $x$

This is dependent upon the first M1 being scored.

A1 Both $x$ = -1 and $x$ = 0 or one complete coordinate . Accept $(0,-16)$ and $(-1, 25e^{-2}-16)$ or $(-1, awrt -12.6)$

A1 CSO. Obtains both solutions from differentiation. Coordinates can be given in any way.

$x$= - 1, 0 $y = \frac{25}{e^2} - 16, -16$ or linked together by coordinate pairs $(0,-16)$ and $(-1, 25e^{-2}-16)$ but the 'pairs' must be correct and exact.

## Notes for Question 4 Continued

(b)

B1 This is a show that question and all elements must be seen

Candidates must 1) State that f($x$)=0 or writes $25x^2e^{2x} - 16 = 0$ or $25x^2e^{2x} = 16$

2) Show at least one intermediate (correct) line with either

$x^2$ or $x$ the subject. Eg $x^2 = \frac{16}{25}e^{-2x}$, $x = \sqrt{\frac{16}{25}e^{-2x}}$ oe

or square rooting $25x^2e^{2x} = 16 \Rightarrow 5xe^x = \pm 4$

or factorising by DOTS to give $(5xe^x + 4)(5xe^x - 4) = 0$

3) Show the given answer $x = \pm\frac{4}{5}e^{-x}$.

Condone the minus sign just appearing on the final line.

A 'reverse' proof is acceptable as long as there is a statement that f(x)=0

(c)

M1 Substitutes $x_0 = 0.5$ into $x = \frac{4}{5}e^{-x} \Rightarrow x_1 = ....$

This can be implied by $x_1 = \frac{4}{5}e^{-0.5}$, or awrt 0.49

A1 $x_1 =$ awrt 0.485 3dp. Mark as the first value given. Don't be concerned by the subscript.

A1 $x_2 =$ awrt 0.492, $x_3 =$ awrt 0.489 3dp. Mark as the second and third values given.

(d)

B1 States $\alpha = 0.49$

B1 Justifies **by**

**either** calculating correctly $f(0.485)$ and $f(0.495)$ to awrt 1sf or 1dp,

$f(0.485) = -0.5, f(0.495) = (+)0.5$ rounded

$f(0.485) = -0.4, f(0.495) = (+)0.4$ truncated

giving a reason – accept change of sign, >0 <0 or $f(0.485) \times f(0.495) < 0$

and giving a minimal conclusion. Eg. Accept hence root or $\alpha = 0.49$

A smaller interval containing the root may be used, eg f (0.49) and f (0.495). Root = 0.49007

**or by** stating that the iteration is oscillating

**or by** calculating by continued iteration to at least the value of $x_4$= awrt 0.491 and stating (or seeing each value round to) 0.49

| Question Number | Scheme | Marks |
|---|---|---|
| 5(a) | $\frac{dx}{dy} = 2\times 3\sec 3y \sec 3y \tan 3y = \left(6\sec^2 3y \tan 3y\right)$ $\left(\text{oe } \frac{6\sin 3y}{\cos^3 3y}\right)$ | M1A1 **(2)** |
| (b) | Uses $\frac{dy}{dx} = \frac{1}{\frac{dx}{dy}}$ to obtain $\frac{dy}{dx} = \frac{1}{6\sec^2 3y \tan 3y}$ | M1 |
| | $\tan^2 3y = \sec^2 3y - 1 = x - 1$ | B1 |
| | Uses $\sec^2 3y = x$ and $\tan^2 3y = \sec^2 3y - 1 = x - 1$ to get $\frac{dy}{dx}$ or $\frac{dx}{dy}$ in just $x$. | M1 |
| | $\Rightarrow \frac{dy}{dx} = \frac{1}{6x(x-1)^{\frac{1}{2}}}$ CSO | A1* **(4)** |
| (c) | $\frac{d^2y}{dx^2} = \frac{0-[6(x-1)^{\frac{1}{2}} + 3x(x-1)^{-\frac{1}{2}}]}{36x^2(x-1)}$ | M1A1 |
| | $\frac{d^2y}{dx^2} = \frac{6-9x}{36x^2(x-1)^{\frac{3}{2}}} = \frac{2-3x}{12x^2(x-1)^{\frac{3}{2}}}$ | dM1A1 |
| | | **(4)** |
| | | **(10 marks)** |
| **Alt 1 to 5(a)** | $x = (\cos 3y)^{-2} \Rightarrow \frac{dx}{dy} = -2(\cos 3y)^{-3} \times -3\sin 3y$ | M1A1 |
| **Alt 2 to 5 (a)** | $x = \sec 3y \times \sec 3y \Rightarrow \frac{dx}{dy} = \sec 3y \times 3\sec 3y \tan 3y + \sec 3y \times 3\sec 3y \tan 3y$ | M1A1 |
| **Alt 1 To 5 (c)** | $\frac{d^2y}{dx^2} = \frac{1}{6}[x^{-1}(-\frac{1}{2})(x-1)^{-\frac{3}{2}} + (-1)x^{-2}(x-1)^{-\frac{1}{2}}]$ | M1A1 |
| | $= \frac{1}{6}x^{-2}(x-1)^{-\frac{3}{2}}[x(-\frac{1}{2}) + (-1)(x-1)]$ | dM1 |
| | $= \frac{1}{12}x^{-2}(x-1)^{-\frac{3}{2}}[2-3x]$ oe | A1 |
| | | **(4)** |

## Notes for Question 5

(a)

M1 Uses the chain rule to get $A\sec 3y\sec 3y\tan 3y = \left(A\sec^2 3y\tan 3y\right)$.

There is no need to get the lhs of the expression. Alternatively could use the chain rule on $(\cos 3y)^{-2} \Rightarrow A(\cos 3y)^{-3}\sin 3y$

or the quotient rule on $\dfrac{1}{(\cos 3y)^2} \Rightarrow \dfrac{\pm A\cos 3y\sin 3y}{(\cos 3y)^4}$

A1 $\dfrac{\mathrm{d}x}{\mathrm{d}y} = 2\times 3\sec 3y\sec 3y\tan 3y$ or equivalent. There is no need to simplify the rhs but both sides must be correct.

(b)

M1 Uses $\dfrac{\mathrm{d}y}{\mathrm{d}x} = \dfrac{1}{\frac{\mathrm{d}x}{\mathrm{d}y}}$ to get an expression for $\dfrac{\mathrm{d}y}{\mathrm{d}x}$. Follow through on their $\dfrac{\mathrm{d}x}{\mathrm{d}y}$

Allow slips on the coefficient but not trig expression.

B1 Writes $\tan^2 3y = \sec^2 3y - 1$ or an equivalent such as $\tan 3y = \sqrt{\sec^2 3y - 1}$ and uses $x = \sec^2 3y$ to obtain either $\tan^2 3y = x - 1$ or $\tan 3y = (x-1)^{\frac{1}{2}}$

All elements **must be present.**

Accept 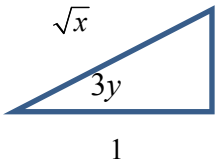

$\sqrt{x-1}$ $\cos 3y = \dfrac{1}{\sqrt{x}} \Rightarrow \tan 3y = \sqrt{x-1}$

If the differential was in terms of $\sin 3y, \cos 3y$ it is awarded for $\sin 3y = \dfrac{\sqrt{x-1}}{\sqrt{x}}$

M1 Uses $\sec^2 3y = x$ and $\tan^2 3y = \sec^2 3y - 1 = x - 1$ or equivalent to get $\dfrac{\mathrm{d}y}{\mathrm{d}x}$ in just $x$. Allow slips on the signs in $\tan^2 3y = \sec^2 3y - 1$.

It may be implied- see below

A1* CSO. This is a given solution and you must be convinced that all steps are shown.

Note that the two method marks may occur the other way around

Eg. $\dfrac{\mathrm{d}x}{\mathrm{d}y} = 6\sec^2 3y\tan 3y = 6x(x-1)^{\frac{1}{2}} \Rightarrow \dfrac{\mathrm{d}y}{\mathrm{d}x} = \dfrac{1}{6x(x-1)^{\frac{1}{2}}}$

Scores the 2nd method

Scores the 1st method

The above solution will score M1, B0, M1, A0

## Notes for Question 5 Continued

Example 1- Scores 0 marks in part (b)

$$\frac{\mathrm{d}x}{\mathrm{d}y} = 6\sec^2 3y \tan 3y \Rightarrow \frac{\mathrm{d}y}{\mathrm{d}x} = \frac{1}{6\sec^2 3x \tan 3x} = \frac{1}{6\sec^2 3x\sqrt{\sec^2 3x - 1}} = \frac{1}{6x(x-1)^{\frac{1}{2}}}$$

Example 2- Scores M1B1M1A0

$$\frac{\mathrm{d}x}{\mathrm{d}y} = 2\sec^2 3y \tan 3y \Rightarrow \frac{\mathrm{d}y}{\mathrm{d}x} = \frac{1}{2\sec^2 3y \tan 3y} = \frac{1}{2\sec^2 3y\sqrt{\sec^2 3y - 1}} = \frac{1}{2x(x-1)^{\frac{1}{2}}}$$

(c) **Using Quotient and Product Rules**

M1 Uses the quotient rule $\frac{vu' - uv'}{v^2}$ with $u = 1$ and $v = 6x(x-1)^{\frac{1}{2}}$ **and** achieving

$u' = 0$ and $v' = A(x-1)^{\frac{1}{2}} + Bx(x-1)^{-\frac{1}{2}}$.

If the formulae are quoted, **both** must be correct. If they are not quoted nor implied by their working allow expressions of the form

$$\cancel{\left(\frac{\mathrm{d}^2y}{\mathrm{d}x^2}\right)} = \frac{0 - [A(x-1)^{\frac{1}{2}} + Bx(x-1)^{-\frac{1}{2}}]}{\left(6x(x-1)^{\frac{1}{2}}\right)^2} \quad \text{or} \quad \cancel{\left(\frac{\mathrm{d}^2y}{\mathrm{d}x^2}\right)} = \frac{0 - A(x-1)^{\frac{1}{2}} \pm Bx(x-1)^{-\frac{1}{2}}}{Cx^2(x-1)}$$

A1 Correct un simplified expression $\frac{\mathrm{d}^2y}{\mathrm{d}x^2} = \frac{0 - [6(x-1)^{\frac{1}{2}} + 3x(x-1)^{-\frac{1}{2}}]}{36x^2(x-1)}$ oe

dM1 Multiply numerator and denominator by $(x-1)^{\frac{1}{2}}$ producing a linear numerator which is then simplified by collecting like terms.

Alternatively take out a common factor of $(x-1)^{-\frac{1}{2}}$ from the numerator and collect like terms from the linear expression

This is dependent upon the 1st M1 being scored.

A1 Correct simplified expression $\frac{\mathrm{d}^2y}{\mathrm{d}x^2} = \frac{2-3x}{12x^2(x-1)^{\frac{3}{2}}}$ oe

## Notes for Question 5 Continued

**(c) Using Product and Chain Rules**

M1 Writes $\frac{dy}{dx} = \frac{1}{6x(x-1)^{\frac{1}{2}}} = Ax^{-1}(x-1)^{-\frac{1}{2}}$ and uses the product rule with $u$ or $v = Ax^{-1}$ and

$v$ or $u = (x-1)^{-\frac{1}{2}}$. If any rule is quoted it must be correct.

If the rules are not quoted nor implied then award if you see an expression of the form

$(x-1)^{-\frac{3}{2}} \times Bx^{-1} \pm C(x-1)^{-\frac{1}{2}} \times x^{-2}$

A1 $\cancel{\frac{d^2y}{dx^2}} = \frac{1}{6}[x^{-1}(-\frac{1}{2})(x-1)^{-\frac{3}{2}} + (-1)x^{-2}(x-1)^{-\frac{1}{2}}]$

dM1 Factorises out / uses a common denominator of $x^{-2}(x-1)^{-\frac{3}{2}}$ producing a linear factor/numerator which must be simplified by collecting like terms. Need a single fraction.

A1 Correct simplified expression $\frac{d^2y}{dx^2} == \frac{1}{12}x^{-2}(x-1)^{-\frac{3}{2}}[2-3x]$ *oe*

(c) **Using Quotient and Chain rules Rules**

M1 Uses the quotient rule $\frac{vu'-uv'}{v^2}$ with $u = (x-1)^{-\frac{1}{2}}$ and $v = 6x$ **and** achieving

$u' = A(x-1)^{-\frac{3}{2}}$ and $v' = B$.

If the formulae is quoted, it must be correct. If it is not quoted nor implied by their working allow an expression of the form

$$\cancel{\left(\frac{d^2y}{dx^2}\right)} = \frac{Cx(x-1)^{-\frac{3}{2}} - D(x-1)^{-\frac{1}{2}}}{Ex^2}$$

A1 Correct un simplified expression $\cancel{\frac{d^2y}{dx^2}} = \frac{6x \times -\frac{1}{2}(x-1)^{-\frac{3}{2}} - (x-1)^{-\frac{1}{2}} \times 6}{(6x)^2}$

dM1 Multiply numerator and denominator by $(x-1)^{\frac{3}{2}}$ producing a linear numerator which is then simplified by collecting like terms.

Alternatively take out a common factor of $(x-1)^{-\frac{3}{2}}$ from the numerator and collect like terms from the linear expression

This is dependent upon the 1st M1 being scored.

A1 Correct simplified expression $\frac{d^2y}{dx^2} = \frac{2-3x}{12x^2(x-1)^{\frac{3}{2}}}$ oe $\frac{d^2y}{dx^2} = \frac{(2-3x)x^{-2}(x-1)^{-\frac{3}{2}}}{12}$

| Notes for Question 5 Continued | |
|---|---|
| (c) | **Using just the chain rule** |
| M1 | Writes $\frac{\mathrm{d}y}{\mathrm{d}x}=\frac{1}{6x(x-1)^{\frac{1}{2}}}=\frac{1}{(36x^3-36x^2)^{\frac{1}{2}}}=(36x^3-36x^2)^{-\frac{1}{2}}$ and proceeds by the chain rule to $A(36x^3-36x^2)^{-\frac{3}{2}}(Bx^2-Cx)$. |
| M1 | Would automatically follow under this method if the first M has been scored |

| Question Number | Scheme | Marks |
|---|---|---|
| 6(a) | $\ln(4-2x)(9-3x), = \ln(x+1)^2$ | M1, M1 |
| | So $36-30x+6x^2 = x^2+2x+1$ and $5x^2-32x+35=0$ | A1 |
| | Solve $5x^2-32x+35=0$ to give $x=\frac{7}{5}$ oe ( Ignore the solution $x=5$ ) | M1A1 |
| | | **(5)** |
| (b) | Take $\log_e$'s to give $\ln 2^x + \ln e^{3x+1} = \ln 10$ | M1 |
| | $x\ln 2 + (3x+1)\ln e = \ln 10$ | M1 |
| | $x(\ln 2 + 3\ln e) = \ln 10 - \ln e \Rightarrow x = ..$ | dM1 |
| | and uses lne = 1 | M1 |
| | $x = \frac{-1+\ln 10}{3+\ln 2}$ | A1 |
| | | **(5)** |
| | **Note that the 4th M mark may occur on line 2** | **(10 marks)** |

**Notes for Question 6**

(a)

M1 Uses addition law on lhs of equation. Accept slips on the signs. If one of the terms is taken over to the rhs it would be for the subtraction law.

M1 Uses power rule for logs write the $2\ln(x+1)$ term as $\ln(x+1)^2$. Condone invisible brackets

A1 Undoes the logs to obtain the 3TQ =0. $5x^2-32x+35=0$. Accept equivalences. The equals zero may be implied by a subsequent solution of the equation.

M1 Solves a quadratic by any allowable method.
The quadratic cannot be a version of $(4-2x)(9-3x)=0$ however.

A1 Deduces $x$ = 1.4 or equivalent. Accept both $x$=1.4 and $x$=5. Candidates do not have to eliminate $x=5$. You may ignore any other solution as long as it is not in the range $-1<x<2$ . Extra solutions in the range scores A0.

| Notes for Question 6 Continued |
|---|
| (b) |

M1 Takes logs of both sides **and** splits LHS using addition law. If one of the terms is taken to the other side it can be awarded for taking logs of both sides **and** using the subtraction law.

M1 Taking both powers down using power rule. It is not wholly dependent upon the first M1 but logs of both sides must have been taken. Below is an example of M0M1

$$\ln 2^x \times \ln e^{3x+1} = \ln 10 \Rightarrow x \ln 2 \times (3x+1) \ln e = \ln 10$$

dM1 This is dependent upon both previous two M's being scored. It can be awarded for a full method to solve their linear equation in $x$. The terms in $x$ must be collected on one side of the equation and factorised. You may condone slips in signs for this mark but the process must be correct and leading to $x = \ldots$

M1 Uses ln e = 1. This could appear in line 2, but it must be part of their equation and not just a statement.

Another example where it could be awarded is $e^{3x+1} = \frac{10}{2^x} \Rightarrow 3x+1 = \ldots$

A1 Obtains answer $x = \frac{-1+\ln 10}{3+\ln 2} = \left(\frac{\ln 10 - 1}{3+\ln 2}\right) = \left(\frac{\log_e 10 - 1}{3+\log_e 2}\right) oe$. **DO NOT ISW HERE**

Note 1: If the candidate takes $\log_{10}$'s of both sides can score M1M1dM1M0A0 for 3 out of 5.

Answer = $x = \frac{-\log e + \log 10}{3\log e + \log 2} = \left(\frac{-\log e + 1}{3\log e + \log 2}\right)$

Note 2: If the candidate writes $x = \frac{-1+\log 10}{3+\log 2}$ without reference to natural logs then award M4 but with hold the last A1 mark, scoring 4 out of 5.

| Question Number | Scheme | Marks |
|---|---|---|
| **Alt 1 to 6(b)** | Writes lhs in e's $\quad 2^x e^{3x+1} = 10 \Rightarrow e^{x\ln 2} e^{3x+1} = 10$ | 1st M1 |
| | $\Rightarrow e^{x\ln 2 + 3x + 1} = 10, \quad x\ln 2 + 3x + 1 = \ln 10$ | 2nd M1, 4th M1 |
| | $x(\ln 2 + 3) = \ln 10 - 1 \Rightarrow x = ..$ | dM1 |
| | $x = \dfrac{-1 + \ln 10}{3 + \ln 2}$ | A1 **(5)** |

**Notes for Question 6 Alt 1**

M1 Writes the lhs of the expression in e's. Seeing $2^x = e^{x\ln 2}$ in their equation is sufficient

M1 Uses the addition law on the lhs to produce a single exponential

dM1 Takes ln's of both sides to produce and attempt to solve a linear equation in $x$
You may condone slips in signs for this mark but the process must be correct leading to $x = ..$

M1 Uses ln e = 1. This could appear in line 2

| Question Number | Scheme | Marks |
|---|---|---|
| **7(a)** | $0 \leqslant f(x) \leqslant 10$ | B1 **(1)** |
| **(b)** | $ff(0) = f(5), \ = 3$ | B1,B1 **(2)** |
| **(c)** | $y = \dfrac{4+3x}{5-x} \Rightarrow y(5-x) = 4+3x$ | |
| | $\Rightarrow 5y - 4 = xy + 3x$ | M1 |
| | $\Rightarrow 5y - 4 = x(y+3) \Rightarrow x = \dfrac{5y-4}{y+3}$ | dM1 |
| | $g^{-1}(x) = \dfrac{5x-4}{3+x}$ | A1 **(3)** |
| **(d)** | $gf(x) = 16 \Rightarrow f(x) = g^{-1}(16) = 4$ oe | M1A1 |
| | $f(x) = 4 \Rightarrow x = 6$ | B1 |
| | $f(x) = 4 \Rightarrow 5 - 2.5x = 4 \Rightarrow x = 0.4$ oe | M1A1 **(5)** |
| | | **(11 marks)** |
| **Alt 1 to 7(d)** | $gf(x) = 16 \Rightarrow \dfrac{4+3(ax+b)}{5-(ax+b)} = 16$ | M1 |
| | $ax + b = x - 2 \quad or \quad 5 - 2.5x$ | A1 |
| | $\Rightarrow x = 6$ | B1 |
| | $\dfrac{4+3(5-2.5x)}{5-(5-2.5x)} = 16 \Rightarrow x = ...$ | M1 |
| | $\Rightarrow x = 0.4$ oe | A1 **(5)** |

## Notes for Question 7

(a)

B1 Correct range. Allow $0 \leqslant f(x) \leqslant 10$, $0 \leqslant f \leqslant 10$, $0 \leqslant y \leqslant 10$, $0 \leqslant \text{range} \leqslant 10$, $[0,10]$

Allow $f(x) \geqslant 0$ and $f(x) \leqslant 10$ but not $f(x) \geqslant 0$ or $f(x) \leqslant 10$

Do Not Allow $0 \leqslant x \leqslant 10$. The inequality must include BOTH ends

(b)

B1 For correct one application of the function at $x$=0

Possible ways to score this mark are f(0)=5, f(5) $0 \to 5 \to \ldots$

B1: 3 ('3' can score both marks as long as no incorrect working is seen.)

(c)

M1 For an attempt to make $x$ or a replaced $y$ the subject of the formula. This can be scored for putting y = g(x), multiplying across, expanding and collecting $x$ terms on one side of the equation. Condone slips on the signs

dM1 Take out a common factor of $x$ (or a replaced y) and divide, to make $x$ subject of formula. Only allow **one sign error** for this mark

A1 Correct answer. No need to state the domain. Allow $g^{-1}(x) = \dfrac{5x-4}{3+x}$ $y = \dfrac{5x-4}{3+x}$

Accept alternatives such as $y = \dfrac{4-5x}{-3-x}$ and $y = \dfrac{5-\frac{4}{x}}{1+\frac{3}{x}}$

(d)

M1 Stating or implying that $f(x) = g^{-1}(16)$. For example accept $\dfrac{4+3f(x)}{5-f(x)} = 16 \Rightarrow f(x) = ..$

A1 Stating $f(x) = 4$ or implying that solutions are where $f(x) = 4$

B1 $x = 6$ and may be given if there is no working

M1 Full method to obtain other value from line $y = 5 - 2.5x$

$5 - 2.5x = 4 \Rightarrow x = \ldots$ .

Alternatively this could be done by similar triangles. Look for $\dfrac{2}{5} = \dfrac{2-x}{4}$ $(oe) \Rightarrow x = ..$

A1 0.4 or 2/5

**Alt 1 to (d)**

M1 Writes $gf(x) = 16$ with a linear $f(x)$. The order of gf($x$) must be correct

Condone invisible brackets. Even accept if there is a modulus sign.

A1 Uses $f(x) = x - 2$ or $f(x) = 5 - 2.5x$ in the equation $gf(x) = 16$

B1 $x = 6$ and may be given if there is no working

M1 Attempt at solving $\dfrac{4+3(5-2.5x)}{5-(5-2.5x)} = 16 \Rightarrow x = \ldots$ . The bracketing must be correct and there must be no more than one error in their calculation

A1 $x = 0.4, \dfrac{2}{5}$ or equivalent

| Question Number | Scheme | Marks |
|---|---|---|
| **8(a)** | $R=\sqrt{\left(7^2+24^2\right)}=25$ | B1 |
| | $\tan\alpha=\frac{24}{7},\quad\Rightarrow\quad\alpha=\text{awrt}\,73.74°$ | M1A1 |
| | | **(3)** |
| **(b)** | maximum value of 24sin$x$ + 7cos$x$ = 25 so $V_{\min}=\frac{21}{25}=(0.84)$ | M1A1 |
| | | **(2)** |
| **(c)** | Distance $AB=\frac{7}{\sin\theta}$, with $\theta=\alpha$ | M1, B1 |
| | So distance = 7.29m $=\frac{175}{24}$m | A1 |
| | | **(3)** |
| **(d)** | $R\cos(\theta-\alpha)=\frac{21}{1.68}\Rightarrow\cos(\theta-\alpha)=0.5$ | M1, A1 |
| | $\theta-\alpha=60\Rightarrow\theta=..,\theta-\alpha=-60\Rightarrow\theta=..$ | dM1, dM1 |
| | $\theta=\text{awrt}\,133.7,13.7$ | A1, A1 |
| | | **(6)** |
| | | **(14 marks)** |

**Notes for Question 8**

(a)

B1 25. Accept 25.0 but not $\sqrt{625}$ or answers that are not exactly 25. Eg 25.0001

M1 For $\tan\alpha=\pm\frac{24}{7},\tan\alpha=\pm\frac{7}{24}$.

If the value of R is used only accept $\sin\alpha=\pm\frac{24}{R},\cos\alpha=\pm\frac{7}{R}$

A1 Accept answers which round to 73.74 – must be in degrees for this mark

(b)

M1 Calculates $V=\frac{21}{their\,'R'}$ NOT - R

A1 Obtains correct answer. $V=\frac{21}{25}$ Accept 0.84

Do not accept if you see incorrect working- ie from $\cos(\theta-\alpha)=-1$ or the minus just disappearing from a previous line.

Questions involving differentiation are acceptable. To score M1 the candidate would have to differentiate $V$ by the quotient rule (or similar) , set $V'$=0 to find $\theta$ and then sub this back into V to find its value.

| Notes for Question 8 Continued |
|---|
| (c) |
| M1 Uses the trig equation $\sin\theta = \frac{7}{AB}$ with a numerical $\theta$ to find $AB = ...$ |
| B1 Uses $\theta =$ their value of $\alpha$ in a trig calculation involving sin. ($\sin\alpha = \frac{AB}{7}$ is condoned) |
| A1 Obtains answer $\frac{175}{24}$ or awrt 7.29 |
| (d) |
| M1 Substitutes $V = 1.68$ and their answer to part (a) in $V = \frac{21}{24\sin\theta + 7\cos\theta}$ to get an equation of the form $R\cos(\theta \pm \alpha) = \frac{21}{1.68}$ or $1.68R\cos(\theta \pm \alpha) = 21$ or $\cos(\theta \pm \alpha) = \frac{21}{1.68R}$ . Follow through on their $R$ and $\alpha$ |
| A1 Obtains $\cos(\theta \pm \alpha) = 0.5$ oe. Follow through on their $\alpha$. It may be implied by later working. |
| dM1 Obtains one value of $\theta$ **in the range** $0 < \theta < 150$ from inverse cos +their α It is dependent upon the first M being scored. |
| dM1 Obtains second angle of $\theta$ **in the range** $0 < \theta < 150$ from inverse cos +their α It is dependent upon the first M being scored. |
| A1 one correct answer awrt $\theta = 133.7$ *or* 13.7 1dp |
| A1 both correct answers awrt $\theta = 133.7$ *and* 13.7 1dp. |
| Extra solutions in the range loses the last A1. |
| Answers in radians, lose the first time it occurs. Answers must be to 3dp |
| For your info $\alpha = 1.287, \theta_1 = 2.334, \theta_2 = 0.240$ |