Centre No.						Paper Reference							Surname	Initial(s)
Candidate No.						5	5	2	5	/	0	6	Signature	

Paper Reference(s)

5525/06

Examiner's use only

Team Leader's use only

Edexcel GCSE

Mathematics A – 1387

Paper 6 (Calculator)

Higher Tier

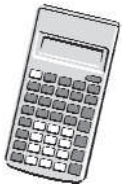

Wednesday 15 June 2005 – Morning

Time: 2 hours

Materials required for examination

Ruler graduated in centimetres and millimetres, protractor, compasses, pen, HB pencil, eraser, calculator. Tracing paper may be used.

Items included with question papers

Nil

Instructions to Candidates

In the boxes above, write your centre number, candidate number, your surname, initials and signature.
Check that you have the correct question paper.
Answer **ALL** the questions in the spaces provided in this question paper.
You must NOT write on the formulae page. Anything you write on the formulae page will gain NO credit.
If you need more space to complete your answer to any question, use additional answer sheets.

Information for Candidates

There are 20 questions in this paper. The total mark for this paper is 100.
The marks for individual questions and the parts of questions are shown in round brackets: e.g. **(2)**.
Calculators may be used.
If your calculator does not have a π button, take the value of π to be 3.142 unless the question instructs otherwise.

Advice to Candidates

Show all stages in any calculations.
Work steadily through the paper. Do not spend too long on one question.
If you cannot answer a question, leave it and attempt the next one.
Return at the end to those you have left out.

This publication may be reproduced only in accordance with Edexcel Limited copyright policy.
©2005 Edexcel Limited.

Printer's Log. No.
M20836A
W850/R5525/57570 6/6/6/6/6/

M 2 0 8 3 6 A 0 1 2 0

Turn over

edexcel

GCSE Mathematics 1387/8

Formulae: Higher Tier

You must not write on this formulae page.
Anything you write on this formulae page will gain NO credit.

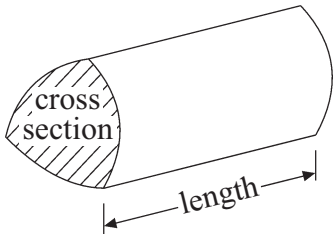

Volume of a prism = area of cross section × length

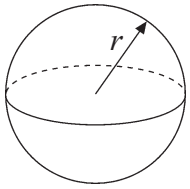

Volume of sphere $= \frac{4}{3}\pi r^3$

Surface area of sphere $= 4\pi r^2$

Volume of cone $= \frac{1}{3}\pi r^2 h$

Curved surface area of cone $= \pi r l$

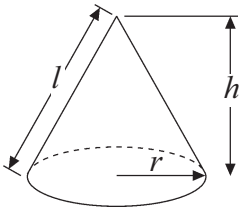

In any triangle ABC

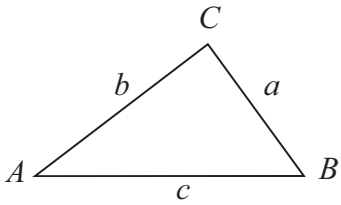

Sine Rule $\frac{a}{\sin A} = \frac{b}{\sin B} = \frac{c}{\sin C}$

Cosine Rule $a^2 = b^2 + c^2 - 2bc \cos A$

Area of triangle $= \frac{1}{2}ab \sin C$

The Quadratic Equation

The solutions of $ax^2 + bx + c = 0$ where $a \neq 0$, are given by

$$x = \frac{-b \pm \sqrt{(b^2 - 4ac)}}{2a}$$

M 2 0 8 3 6 A 0 2 2 0

Leave blank

Answer ALL TWENTY questions.

Write your answers in the spaces provided.

You must write down all stages in your working.

1. (a) Make t the subject of the formula $v = u + 5t$

$t =$ .....
(2)

(b) Solve $\dfrac{x-3}{5} = x - 5$

$x =$ .....
(3)

(Total 5 marks)

Q1

2. Three women earned a total of £36
They shared the £36 in the ratio 7:3:2

Donna received the largest amount.

(a) Work out the amount Donna received.

£.....
(3)

A year ago, Donna weighed 51.5 kg.
Donna now weighs $8\frac{1}{2}$% less.

(b) Work out how much Donna now weighs.
Give your answer to an appropriate degree of accuracy.

..... kg
(4)

(Total 7 marks)

Q2

Leave blank

3. The equation

$$x^3 - 4x = 24$$

has a solution between 3 and 4.
Use a trial and improvement method to find this solution.
Give your answer correct to 1 decimal place.
You must show **all** your working.

x = ...

(Total 4 marks)

Q3

M 2 0 8 3 6 A 0 4 2 0

Leave blank

4.

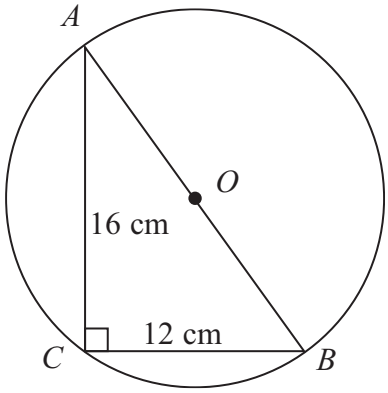

Diagram **NOT** accurately drawn

The diagram shows triangle *ABC* and a circle, centre *O*.
A, *B* and *C* are points on the circumference of the circle.
AB is a diameter of the circle.

AC = 16 cm and *BC* = 12 cm.

(a) Angle *ACB* = 90°.
Give a reason why.

.....
(1)

(b) Work out the diameter *AB* of the circle.

..... cm
(3)

(c) Work out the area of the circle.
Give your answer correct to 3 significant figures.

..... cm^2
(3)

Q4

(Total 7 marks)

M 2 0 8 3 6 A 0 5 2 0

Turn over

Leave blank

5. The table shows information about the number of hours that 120 children used a computer last week.

Number of hours (h)	Frequency
$0 < h \leqslant 2$	10
$2 < h \leqslant 4$	15
$4 < h \leqslant 6$	30
$6 < h \leqslant 8$	35
$8 < h \leqslant 10$	25
$10 < h \leqslant 12$	5

(a) Work out an estimate for the mean number of hours that the children used a computer. Give your answer correct to two decimal places.

..... hours
(4)

(b) Complete the cumulative frequency table.

Number of hours (h)	Cumulative frequency
$0 < h \leqslant 2$	10
$0 < h \leqslant 4$	
$0 < h \leqslant 6$	
$0 < h \leqslant 8$	
$0 < h \leqslant 10$	
$0 < h \leqslant 12$	

(1)

Leave blank

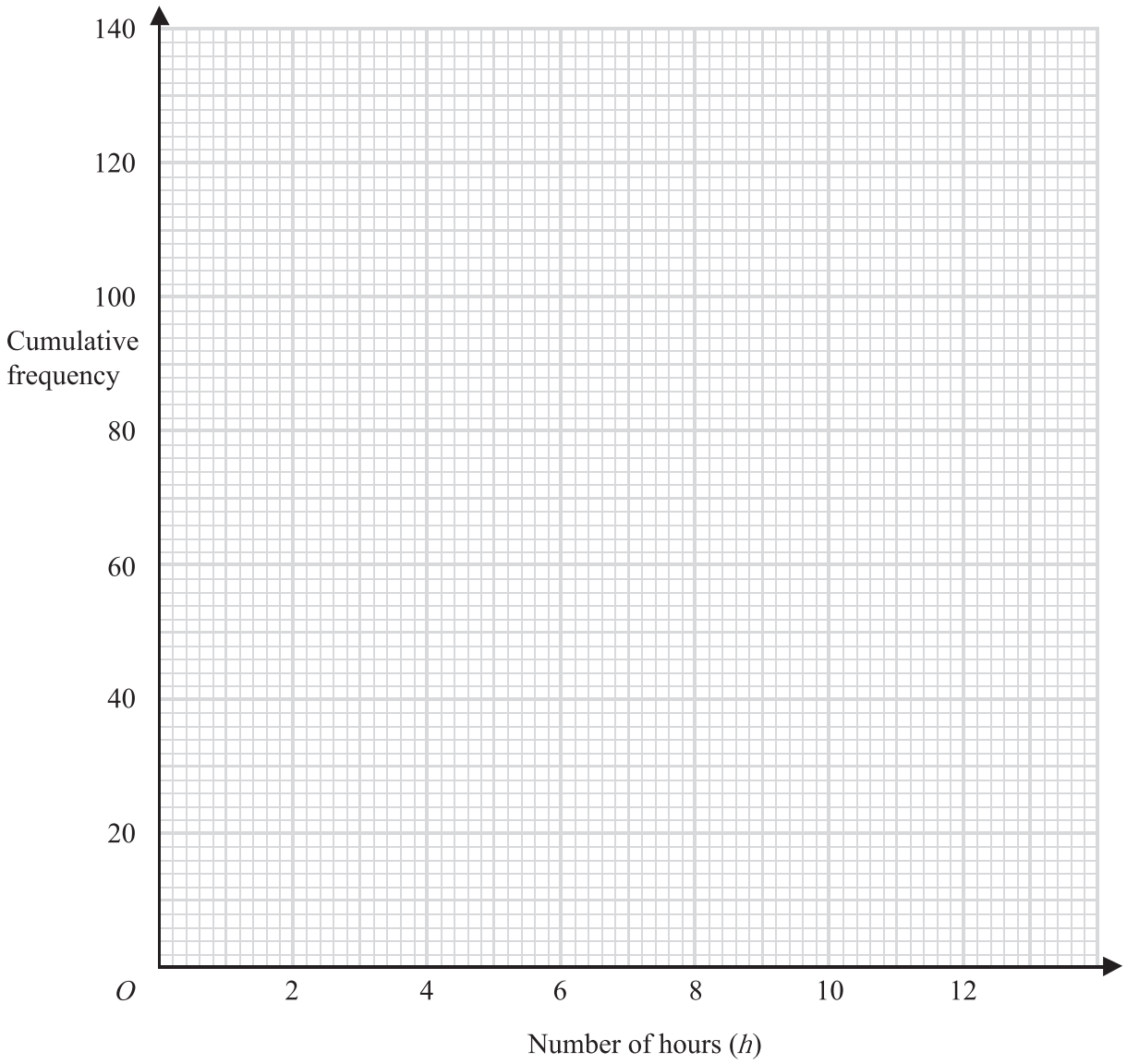

(c) On the grid, draw a cumulative frequency graph for your table.

(2)

(d) Use your graph to find an estimate for the number of children who used a computer for **less** than 7 hours last week.

.....

(2)

(Total 9 marks)

Q5

Leave blank

6. (a) Simplify $a^3 \times a^4$

.....
(1)

(b) Simplify $3x^2y \times 5xy^3$

.....
(2)

(c) Simplify $\dfrac{(x-1)^2}{x-1}$

.....
(1)

(d) Factorise $a^2 - 9b^2$

.....
(2)

(Total 6 marks)

Q6

7. In a sale, normal prices are reduced by 20%.

Andrew bought a saddle for his horse in the sale.
The sale price of the saddle was £220

SALE
20% OFF

Calculate the normal price of the saddle.

£ .....
(Total 3 marks)

Q7

M 2 0 8 3 6 A 0 8 2 0

Leave blank

8. Solve

$$x + 2y = 4$$
$$3x - 4y = 7$$

$x =$ .....

$y =$ .....

(Total 3 marks)

Q8

9. Work out $(3.2\times10^5) \times (4.5\times10^4)$
Give your answer in standard form correct to 2 significant figures.

.....

(Total 2 marks)

Q9

Leave blank

10.

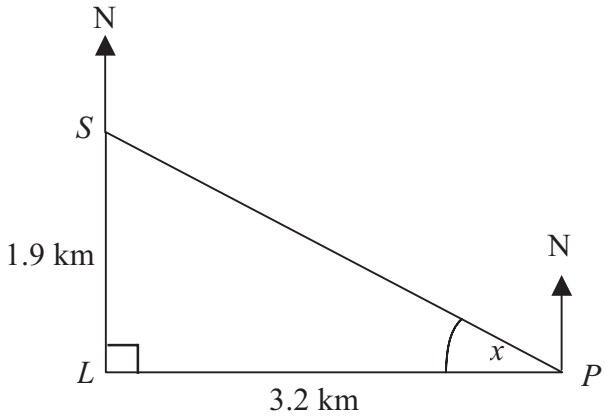

Diagram **NOT** accurately drawn

A lighthouse, L, is 3.2 km due West of a port, P.
A ship, S, is 1.9 km due North of the lighthouse, L.

(a) Calculate the size of the angle marked x.
Give your answer correct to 3 significant figures.

x = ... °
(3)

(b) Find the bearing of the port, P, from the ship, S.
Give your answer correct to 3 significant figures.

..... °
(1)

(Total 4 marks)

Q10

M 2 0 8 3 6 A 0 1 0 2 0

Leave blank

11.

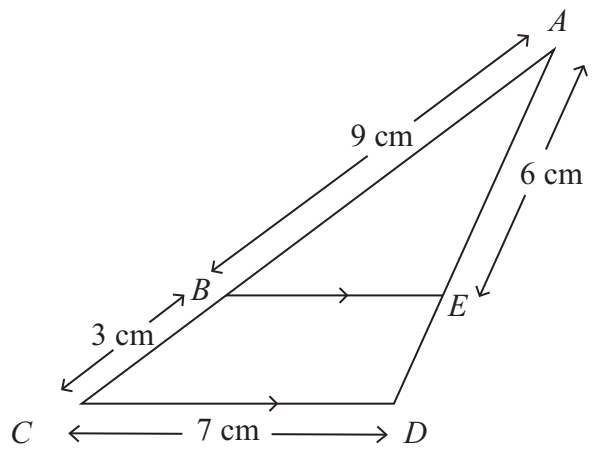

Diagram **NOT** accurately drawn

BE is parallel to *CD*.
AB = 9 cm, *BC* = 3 cm, *CD* = 7 cm, *AE* = 6 cm.

(a) Calculate the length of *ED*.

..... cm
(2)

(b) Calculate the length of *BE*.

..... cm
(2)

(Total 4 marks)

Q11

M 2 0 8 3 6 A 0 1 1 2 0

Turn over

Leave blank

12.

$$P = \pi r + 2r + 2a$$

$P = 84$
$r = 6.7$

(a) Work out the value of a.
Give your answer correct to 3 significant figures.

$a =$ .....
(3)

(b) Make r the subject of the formula

$$P = \pi r + 2r + 2a$$

$r =$ .....
(3)

(Total 6 marks)

Q12

M 2 0 8 3 6 A 0 1 2 2 0

Leave blank

13.

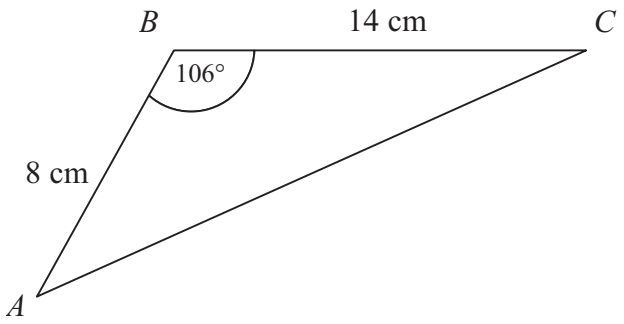

Diagram **NOT** accurately drawn

ABC is a triangle.
AB = 8 cm
BC = 14 cm
Angle *ABC* = 106°

Calculate the area of the triangle.
Give your answer correct to 3 significant figures.

..... cm^2

(Total 3 marks)

Q13

M 2 0 8 3 6 A 0 1 3 2 0

Leave blank

14. Bill invests £500 on 1st January 2004 at a compound interest rate of R% per annum.

The value, £V, of this investment after n years is given by the formula

$$V = 500 \times (1.045)^n$$

(a) Write down the value of R.

R = ...
(1)

(b) Use your calculator to find the value of Bill's investment after 20 years.

£.....
(2)

(Total 3 marks)

Q14

M 2 0 8 3 6 A 0 1 4 2 0

Leave blank

15.

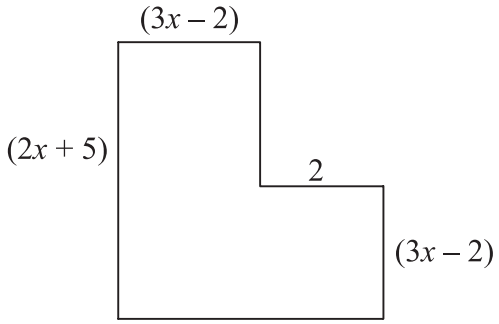

Diagram **NOT** accurately drawn

The diagram below shows a 6-sided shape.
All the corners are right angles.
All measurements are given in centimetres.

The area of the shape is 25 cm^2.

(a) Show that $6x^2 + 17x - 39 = 0$

(3)

(b) (i) Solve the equation

$6x^2 + 17x - 39 = 0$

x = ... or x = ...

(ii) Hence work out the length of the longest side of the shape.

..... cm
(4)

(Total 7 marks)

Q15

M 2 0 8 3 6 A 0 1 5 2 0

Turn over

Leave blank

16. Jeremy designs a game for a school fair.

He has two 5-sided spinners.
The spinners are equally likely to land on each of their sides.

One spinner has 2 red sides, 1 green side and 2 blue sides.
The other spinner has 3 red sides, 1 yellow side and 1 blue side.

(a) Calculate the probability that the two spinners will land on the same colour.

.....
(3)

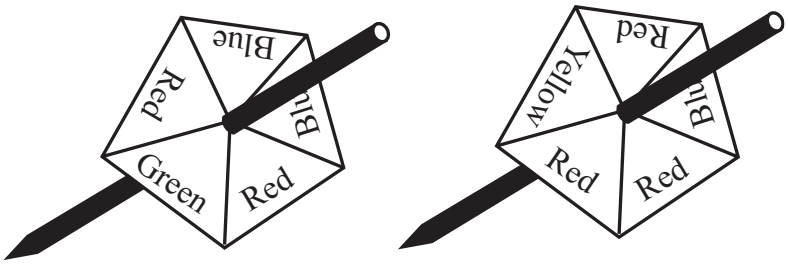

The game consists of spinning each spinner once.
It costs 20p to play the game.

To win a prize both spinners must land on the same colour.
The prize for a win is 50p.

100 people play the game.

(b) Work out an estimate of the profit that Jeremy should expect to make.

£ .....
(2)

(Total 5 marks)

Q16

M 2 0 8 3 6 A 0 1 6 2 0

Leave blank

17.

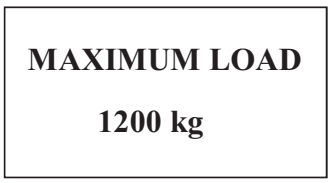

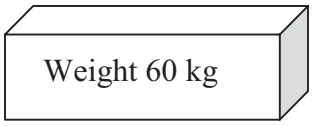

Peter transports metal bars in his van.

The van has a safety notice "Maximum Load 1200 kg".
Each metal bar has a label "Weight 60 kg".

For safety reasons Peter assumes that

1200 is rounded correct to 2 significant figures
and 60 is rounded correct to 1 significant figure.

Calculate the greatest number of bars that Peter can **safely** put into the van if his assumptions are correct.

.....

(Total 4 marks)

Q17

18. Simplify fully

(a) $(3xy^2)^4$

.....

(2)

(b) $\dfrac{x^2 - 3x}{x^2 - 8x + 15}$

.....

(3)

(Total 5 marks)

Q18

Leave blank

19.

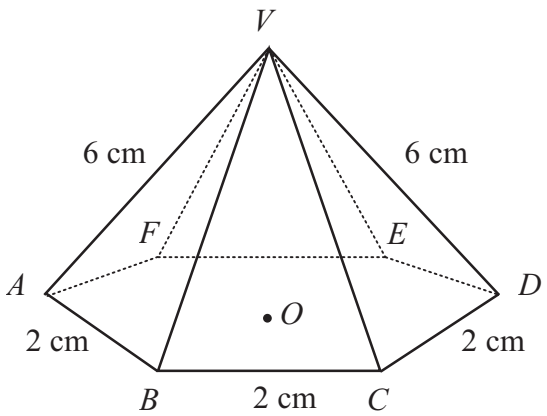

Diagram **NOT** accurately drawn

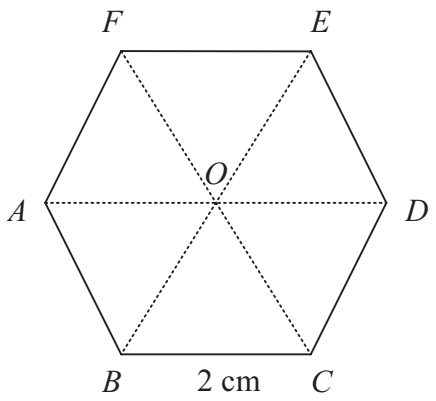

Diagram **NOT** accurately drawn

The diagram shows a pyramid. The apex of the pyramid is V.
Each of the sloping edges is of length 6 cm.

The base of the pyramid is a regular hexagon with sides of length 2 cm.
O is the centre of the base.

(a) Calculate the height of V above the base of the pyramid.
Give your answer correct to 3 significant figures.

..... cm
(2)

M 2 0 8 3 6 A 0 1 8 2 0

Leave blank

(b) Calculate the size of angle *DVA*.
Give your answer correct to 3 significant figures.

..... °
(3)

(c) Calculate the size of angle *AVC*.
Give your answer correct to 3 significant figures.

..... °
(4)

(Total 9 marks)

Q19

Leave blank

20. The graph of $y = \mathrm{f}(x)$ is shown on the grids.

(a)

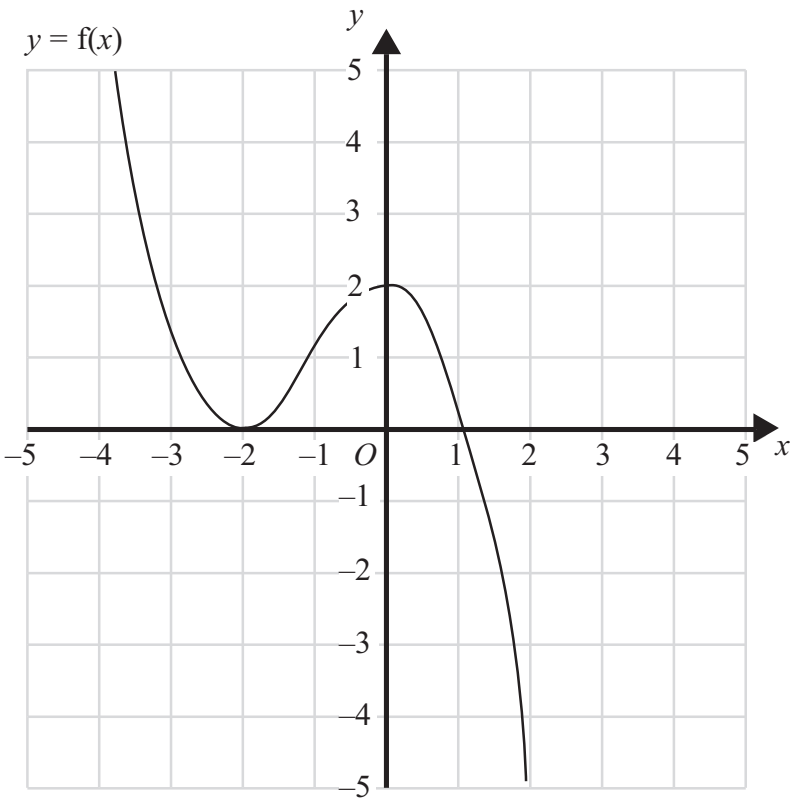

On this grid, sketch the graph of $y = \mathrm{f}(x - 1)$

(2)

(b)

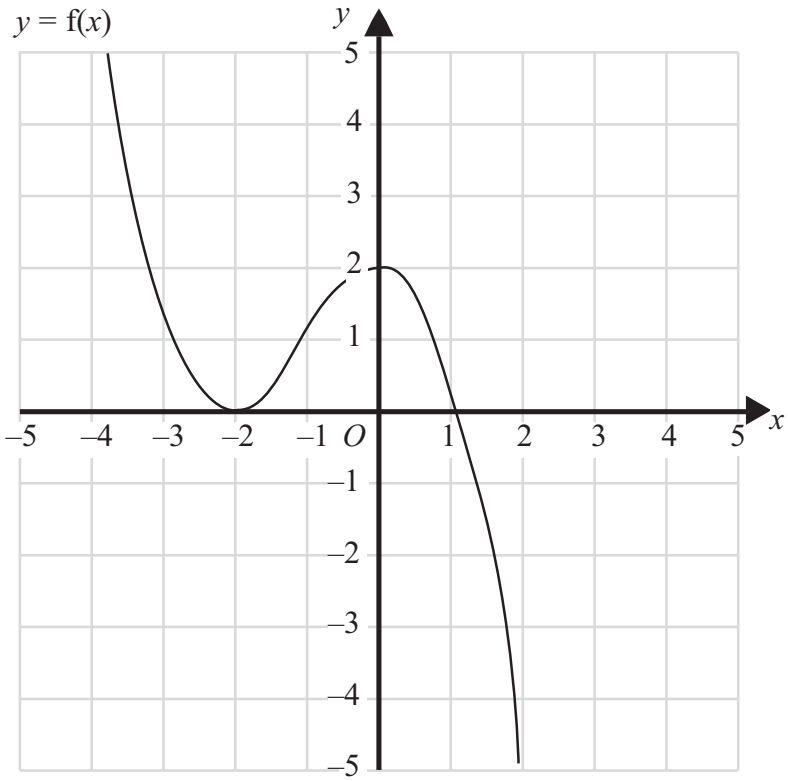

On this grid, sketch the graph of $y = 2\mathrm{f}(x)$

(2)

(Total 4 marks)

Q20

TOTAL FOR PAPER: 100 MARKS

END

M 2 0 8 3 6 A 0 2 0 2 0